What time is it?

1. Look at the clock and write.

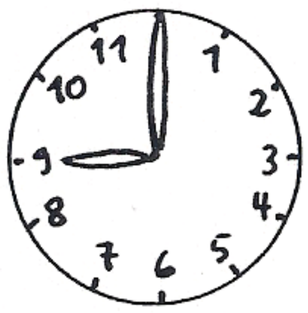

one

two

1) It is nine o'clock.

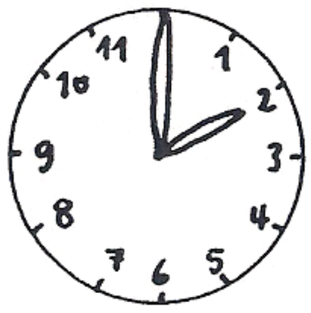

four

2) It is _____ o'clock.

seven

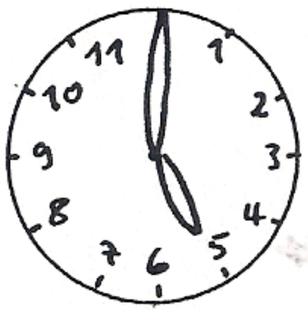

three

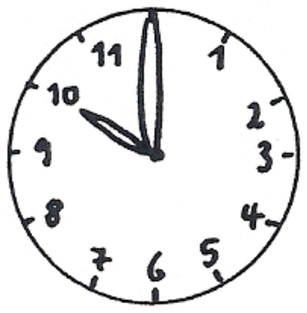

3) It is _____ o'clock.

4) It is _____ o'clock.

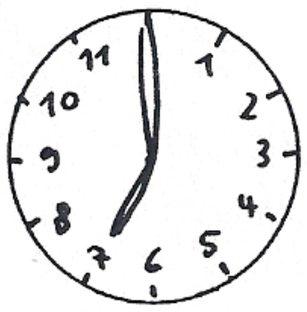

five

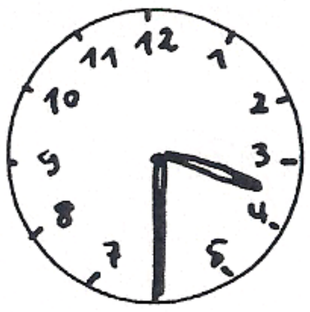

six

5) It is _____ o'clock.

6)

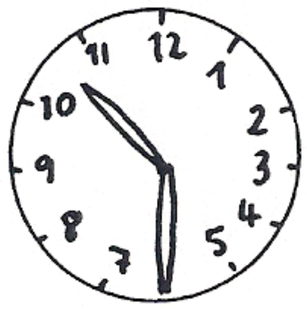

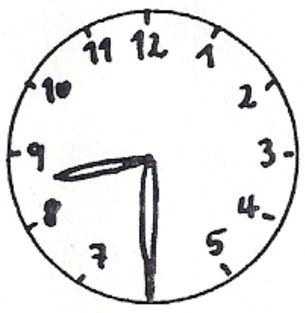

It is half past three.

eight

nine

ten

7) It is half past _____ .

8) It is half past _____ .

*2.

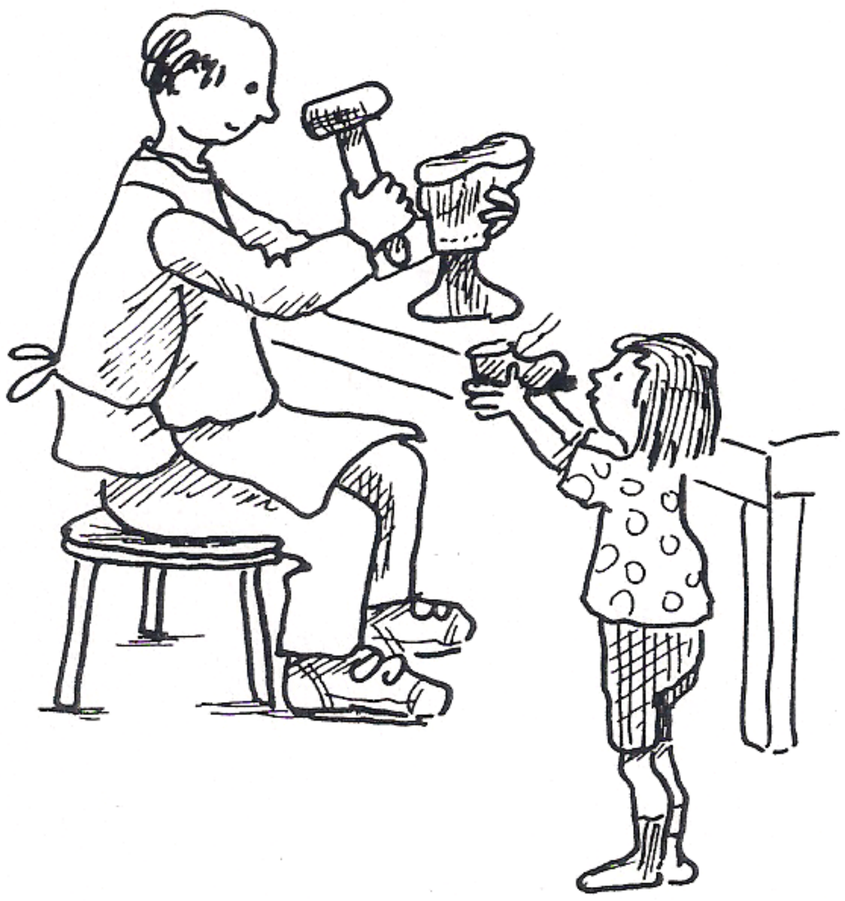

Read the old English rhyme.*

Cobbler, cobbler, mend my shoe,
get it done by half past two;
stitch it up and stitch it down,
then I'll give you half a crown.

© Persen Verlag, Horneburg/Niederelbe 2001

Persen® Bergedorfer®
Best.-Nr. 2354